Please write clearly in block capitals.

Centre number | | | | | | Candidate number | | | | |

Surname _____

Forename(s) _____

Candidate signature _____

AS
PHYSICS

Paper 1

Tuesday 23 May 2017 Morning Time allowed: 1 hour 30 minutes

Materials

For this paper you must have:
- a pencil and a ruler
- a scientific calculator
- a Data and Formulae booklet.

Instructions
- Use black ink or black ball-point pen.
- Fill in the boxes at the top of this page.
- Answer **all** questions.
- You must answer the questions in the spaces provided. Do not write outside the box around each page or on blank pages.
- Do all rough work in this book. Cross through any work you do not want to be marked.
- Show all your working.

Information
- The marks for questions are shown in brackets.
- The maximum mark for this paper is 70.
- You are expected to use a scientific calculator where appropriate.
- A Data and Formulae Booklet is provided as a loose insert.

For Examiner's Use	
Question	Mark
1	
2	
3	
4	
5	
6	
7	
TOTAL	

Do not write outside the box

Answer **all** questions.

0 1

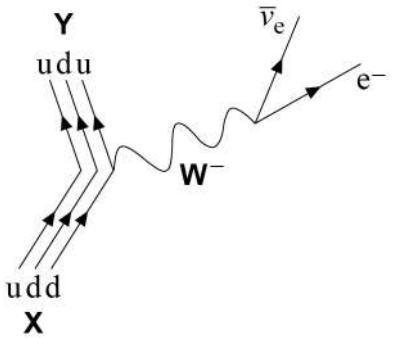

Figure 1

Figure 1 represents the decay of a particle **X** into a particle **Y** and two other particles.

The quark structure of particles **X** and **Y** are shown in the diagram.

0 1 . 1 Deduce the name of particle **X**.

[1 mark]

_____

0 1 . 2 State the type of interaction that occurs in this decay.

[1 mark]

_____

0 1 . 3 State the class of particles to which the $\mathbf{W^-}$ belongs.

[1 mark]

_____

Do not write outside the box

0 1 . 4 Show clearly how charge and baryon number are conserved in this interaction.

You should include reference to all the particles, including the quarks, in your answer.

[2 marks]

0 1 . 5 Name the only stable baryon.

[1 mark]

0 1 . 6 A muon is an unstable particle.

State the names of the particles that are produced when a muon decays.

[1 mark]

7

Turn over for the next question

Do not write outside the box

0 2

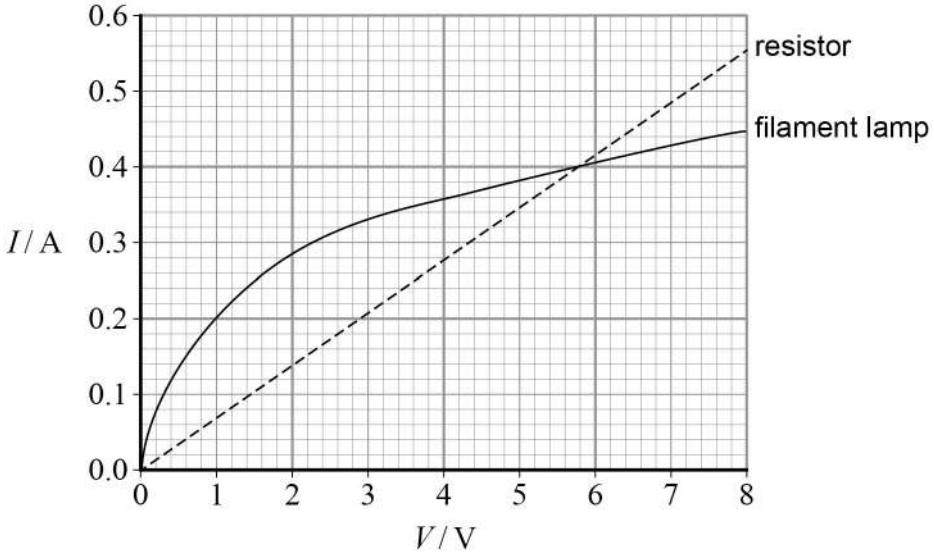

Figure 2

Figure 2 shows the current–voltage (I–V) characteristics for a resistor and a filament lamp.

0 2 . 1 Explain, in terms of electron motion, why the I–V characteristic for the filament lamp is a curve.

[4 marks]

Do not write outside the box

0 2 . 2 Determine the resistance of the resistor.

[1 mark]

resistance = _____ Ω

0 2 . 3 The resistor and the filament lamp are connected in series with a supply of variable emf and negligible internal resistance.

Determine the emf that produces a current of $0.18\ \mathrm{A}$ in the circuit.

[3 marks]

emf = _____ V

0 2 . 4 The resistor and filament lamp are now connected in parallel.

Determine the resistance of the parallel combination when the emf of the supply is adjusted to be $4.0\ \mathrm{V}$.

[3 marks]

resistance = _____ Ω

Question 2 continues on the next page

Do not write outside the box

0 2 . 5 The resistance of the filament lamp at its working temperature is $14\ \Omega$.
The filament has a length of $0.36\ \mathrm{m}$ and a diameter of $32\ \mu\mathrm{m}$.

Calculate the resistivity of the metal that is used for the filament when the lamp is at its working temperature.

Give an appropriate unit for your answer.

[3 marks]

resistivity = _____ unit _____

14

Do not write outside the box

0 3 An electric wheelchair, powered by a battery, allows the user to move around independently.

One type of electric wheelchair has a mass of 55 kg. The maximum distance it can travel on level ground is 12 km when carrying a user of mass 65 kg and travelling at its maximum speed of $1.5\ \mathrm{m\ s^{-1}}$.

The battery used has an emf of 12 V and can deliver 7.2×10^4 C as it discharges fully.

0 3 . 1 Show that the average power output of the battery during the journey is about 100 W.

[3 marks]

0 3 . 2 During the journey, forces due to friction and air resistance act on the wheelchair and its user.

Assume that all the energy available in the battery is used to move the wheelchair and its user during the journey.

Calculate the total mean resistive force that acts on the wheelchair and its user.

[2 marks]

total mean resistive force = _____ N

Question 3 continues on the next page

Do not write outside the box

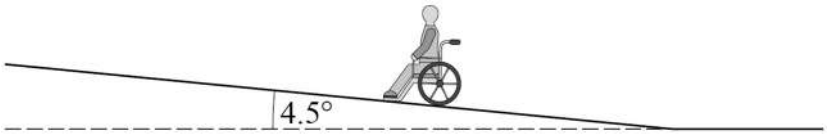

Figure 3

Figure 3 shows the wheelchair and its user travelling up a hill. The hill makes an angle of $4.5°$ to the horizontal.

0 3 . 3 Calculate the force that gravity exerts on the wheelchair and its user parallel to the slope.

[1 mark]

force parallel to the slope = _____ N

0 3 . 4 Calculate the maximum speed of the wheelchair and its user when travelling up this hill when the power output of the battery is 100 W.

Assume that the resistive forces due to friction and air resistance are the same as in question **03.2**.

[2 marks]

maximum speed = _____ $m\ s^{-1}$

Do not write outside the box

0 3 . 5 Explain how and why the maximum range of the wheelchair on level ground is affected by

- the mass of the user
- the speed at which the wheelchair travels.

[4 marks]

Effect of mass _____

_____

_____

_____

_____

_____

Effect of speed _____

_____

_____

_____

_____

_____

12

Turn over for the next question

Do not write outside the box

0 4

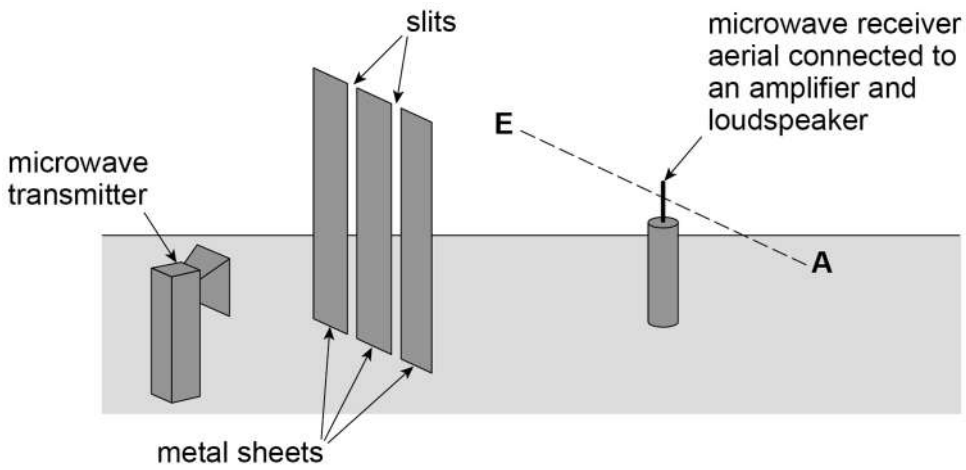

Figure 4

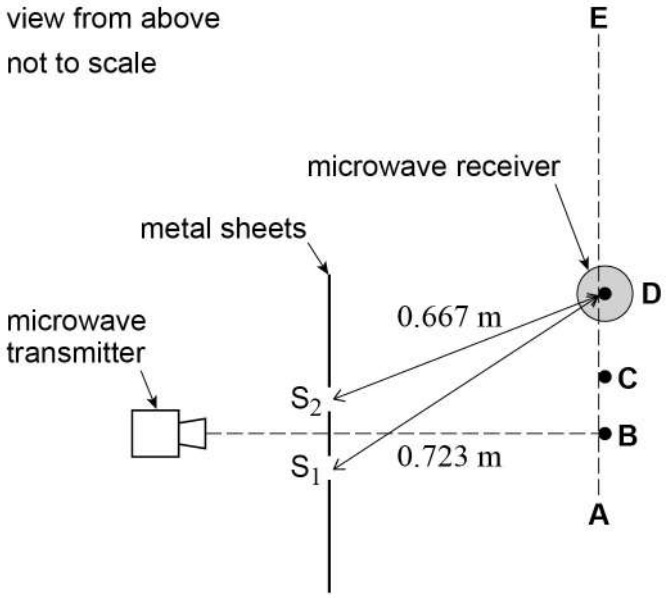

Figure 5

Figure 4 shows an arrangement used to investigate double slit interference using microwaves. **Figure 5** shows the view from above.

The microwaves from the transmitter are polarised. These waves are detected by the aerial in the microwave receiver (probe). The aerial is a vertical metal rod.

The receiver is moved along the dotted line **AE**. As it is moved, maximum and minimum signals are detected. Maximum signals are first detected at points **B** and **C**. The next maximum signal is detected at the position **D** shown in **Figure 5**.

Figure 5 shows the distances between each of the two slits, S_1 and S_2, and the microwave receiver when the aerial is in position **D**.
S_1D is 0.723 m and S_2D is 0.667 m.

Do not write outside the box

0 4 . 1 Explain why the signal strength falls to a minimum between **B** and **C**, and between **C** and **D**.

[3 marks]

0 4 . 2 Determine the frequency of the microwaves that are transmitted.

[3 marks]

frequency = _____ Hz

Question 4 continues on the next page

Do not write outside the box

0 4 . 3 The intensity of the waves passing through each slit is the same.

Explain why the minimum intensity between **C** and **D** is not zero.

[2 marks]

0 4 . 4 The vertical aerial is placed at position **B** and is rotated slowly through $90°$ until it lies along the direction **AE**.

State and explain the effect on the signal strength as it is rotated.

[3 marks]

11

Do not write outside the box

Turn over for the next question

DO NOT WRITE ON THIS PAGE
ANSWER IN THE SPACES PROVIDED

Do not write outside the box

0 5

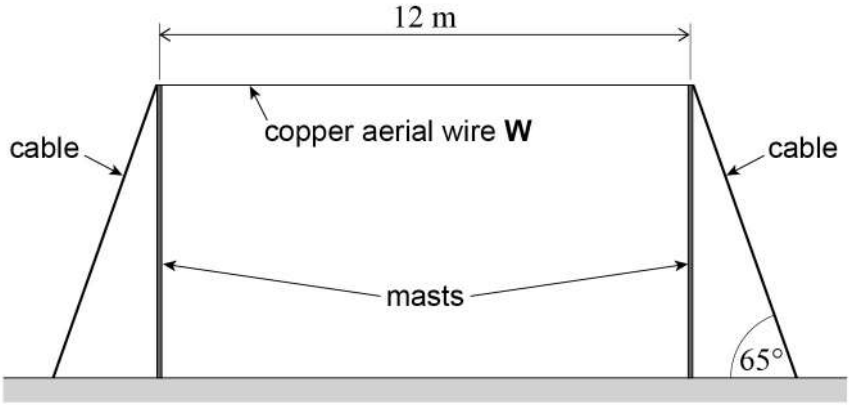

Figure 6

Figure 6 shows a structure that supports a horizontal copper aerial wire **W** used for transmitting radio signals.

The copper aerial wire is $12\ \mathrm{m}$ long and its area of cross-section is $1.6 \times 10^{-5}\ \mathrm{m}^2$. The tension in the copper aerial wire is $5.0 \times 10^2\ \mathrm{N}$.

Young modulus of copper = $1.2 \times 10^{11}\ \mathrm{Pa}$

0 5 . 1 Show that the extension produced in a $12\ \mathrm{m}$ length of the aerial wire when the tension is $5.0 \times 10^2\ \mathrm{N}$ is less than $4\ \mathrm{mm}$.

[2 marks]

Do not write outside the box

0 5 . 2 The cables that support each mast are at an angle of 65° to the horizontal.

Calculate the tension in each supporting cable so that there is no resultant horizontal force on either mast.

[1 mark]

tension = _____ N

0 5 . 3 When wind blows, stationary waves can be formed on the aerial wire.

Explain how stationary waves are produced and why only waves of specific frequencies can form on the aerial wire.

[4 marks]

_____

_____

_____

_____

_____

_____

_____

_____

_____

_____

_____

Question 5 continues on the next page

Do not write outside the box

0 5 . 4 Calculate the mass of a $1.0\ \mathrm{m}$ length of the aerial wire.

Density of copper = $8900\ \mathrm{kg\ m^{-3}}$

[1 mark]

mass = _____ kg

0 5 . 5 Calculate the frequency of the wave when the third harmonic is formed on the aerial wire.

[2 marks]

frequency = _____ Hz

0 5 . 6

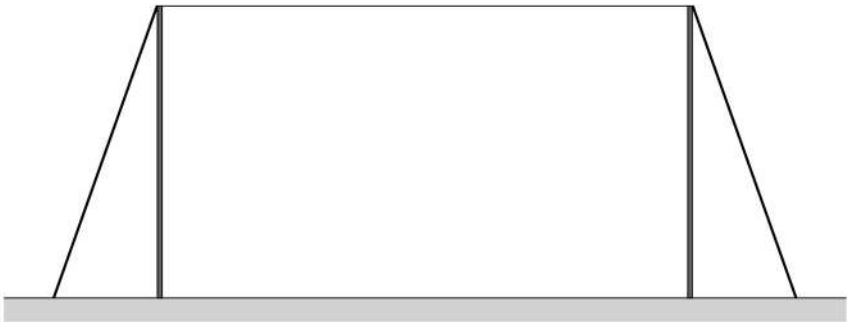

Figure 7

Sketch, on **Figure 7**, the standing wave on the wire when the third harmonic is formed.

[1 mark]

Do not write outside the box

0 5 . 7 High winds produce large amplitudes of vibration of the aerial wire.

Explain why the wire may sag when the high wind stops.

[2 marks]

_____

_____

_____

_____

13

Turn over for the next question

Do not write outside the box

There are no questions printed on this page

DO NOT WRITE ON THIS PAGE
ANSWER IN THE SPACES PROVIDED

Do not write outside the box

0 6 Which statement suggests that electrons have wave properties?
Tick (✓) the correct answer.

[1 mark]

Electrons are emitted in photoelectric effect experiments. ☐

Electrons are released when atoms are ionised. ☐

Electrons produce dark rings in diffraction experiments. ☐

Electron transitions in atoms produce line spectra. ☐

1

Turn over for the next question

Do not write outside the box

0 7

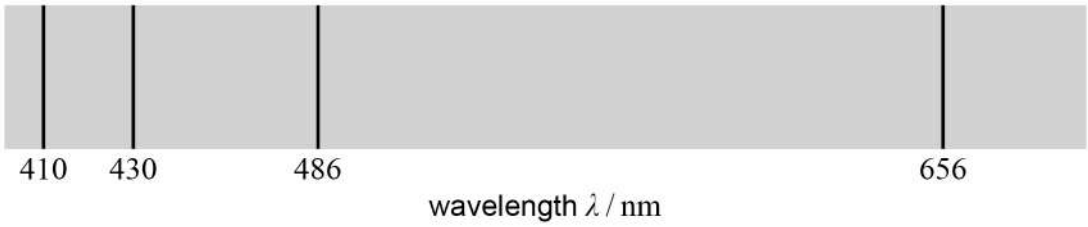

Figure 8

In a discharge tube a high potential difference is applied across hydrogen gas contained in the tube. This causes the hydrogen gas to emit light that can be used to produce the visible line spectrum shown in **Figure 8**.

The visible line spectrum in **Figure 8** has been used to predict some of the electron energy levels in a hydrogen atom.

The energy levels predicted from the visible line spectrum are those between 0 and –3.40 eV in the energy level diagram.

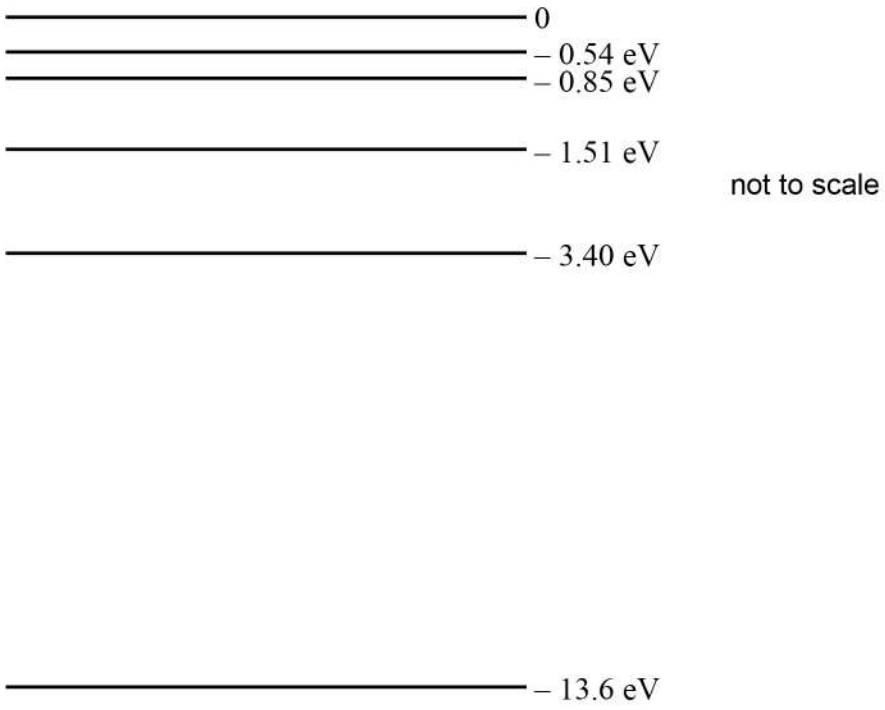

Figure 9

Some of the predicted energy levels are shown in **Figure 9**.

Do not write outside the box

0 7 . 1 Calculate the energy, in eV, of a photon of light that has the lowest frequency in the visible hydrogen spectrum shown in **Figure 8**.

[3 marks]

energy of photon = _____ eV

0 7 . 2 Identify the state of an electron in the energy level labelled 0.

[1 mark]

_____

_____

0 7 . 3 Identify the state of an electron that is in the energy level labelled –13.6 eV.

[1 mark]

_____

_____

_____

0 7 . 4 Explain why the energy levels are negative.

[1 mark]

_____

_____

_____

Question 7 continues on the next page

Do not write outside the box

0 7 . 5 Discuss how the discharge tube is made to emit electromagnetic radiation of specific frequencies.

In your answer you should:

- explain why there must be a high potential difference across the tube
- discuss how the energy level diagram in **Figure 9** predicts the spectrum shown in **Figure 8**
- show how one of the wavelengths of light is related to two of the energy levels in the energy level diagram.

[6 marks]

Do not write outside the box

12

END OF QUESTIONS

Do not write outside the box

There are no questions printed on this page

DO NOT WRITE ON THIS PAGE
ANSWER IN THE SPACES PROVIDED

Copyright Information

For confidentiality purposes, from the November 2015 examination series, acknowledgements of third party copyright material will be published in a separate booklet rather than including them on the examination paper or support materials. This booklet is published after each examination series and is available for free download from www.aqa.org.uk after the live examination series.

Permission to reproduce all copyright material has been applied for. In some cases, efforts to contact copyright-holders may have been unsuccessful and AQA will be happy to rectify any omissions of acknowledgements. If you have any queries please contact the Copyright Team, AQA, Stag Hill House, Guildford, GU2 7XJ.

Copyright © 2017 AQA and its licensors. All rights reserved.